Prénom:_____ Numération

Date: _____

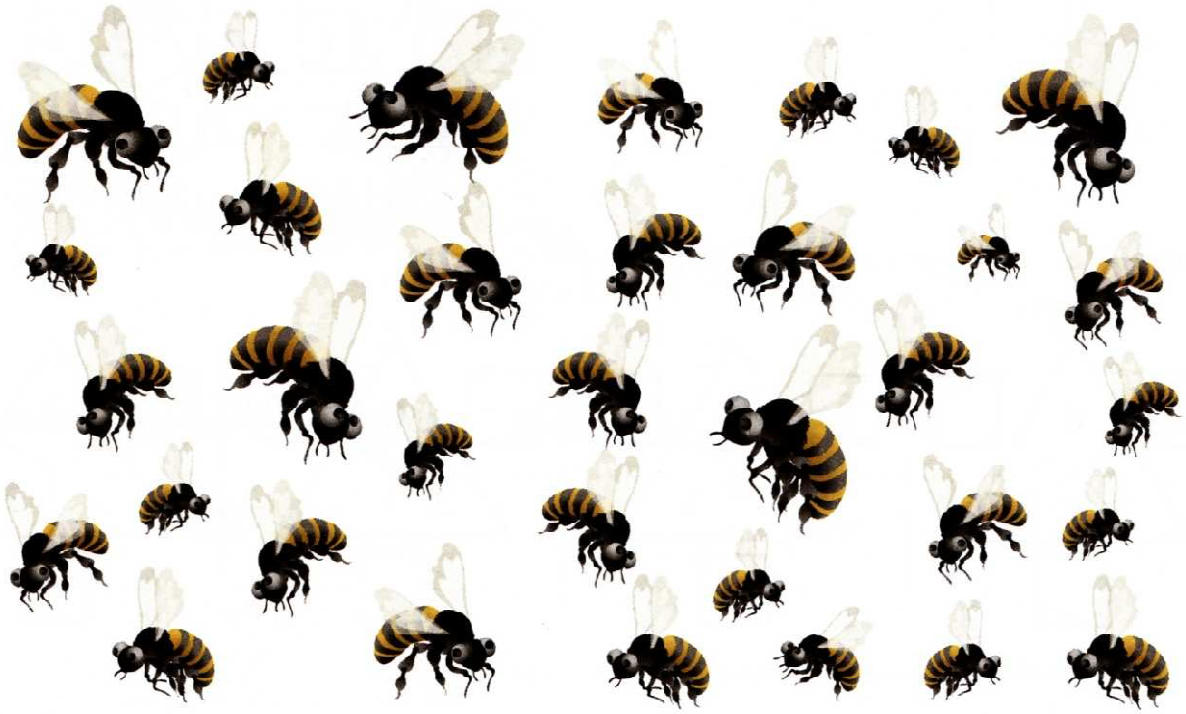

Fais des paquets de 10 abeilles et écris combien il y en a.

Nombre d'abeilles : .....

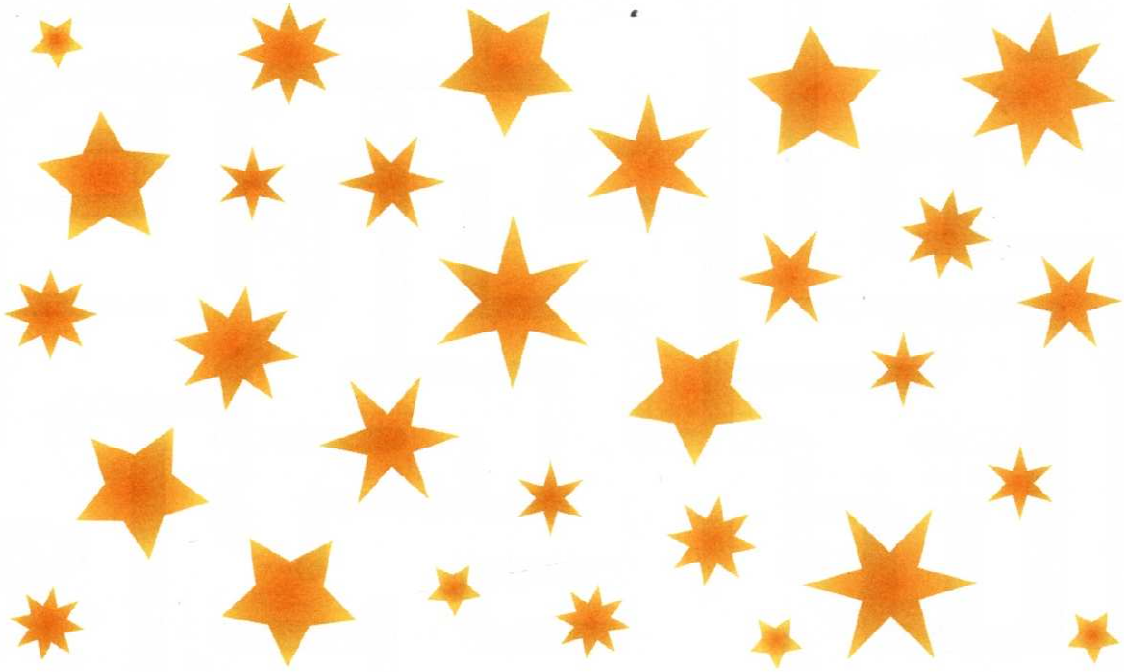

Fais des paquets de 10 et écris combien il y en a.

Nombre d'étoiles : .....

Prénom:_____ Numération

Date: _____

Fais des paquets de 10, écris l'opération et écris combien il y en a.

♉♉♉♉♉♉♉♉♉♉♉

♉♉♉♉♉♉♉♉♉♉♉

♉♉♉♉♉♉♉♉♉♉♉

_____

Il y a ____ dessins

Fais des paquets de 10, écris l'opération et écris combien il y en a.

⌘⌘⌘⌘⌘⌘⌘⌘⌘

⌘⌘⌘⌘⌘⌘⌘⌘⌘

⌘⌘⌘⌘⌘⌘⌘⌘⌘

⌘

_____

Il y a ____ dessins

Prénom: _____ Date: _____

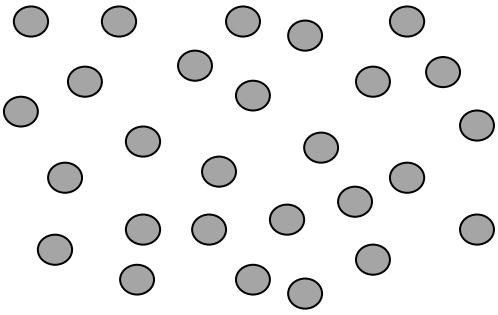

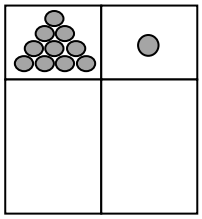

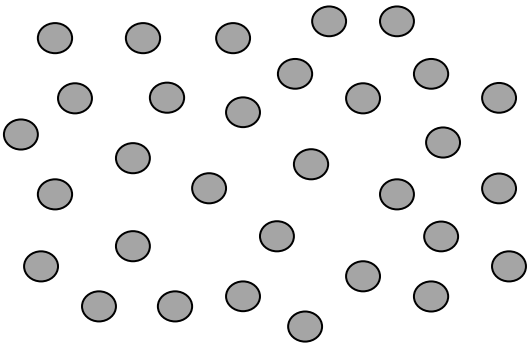

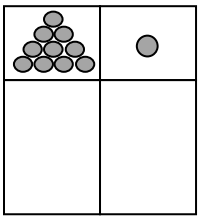

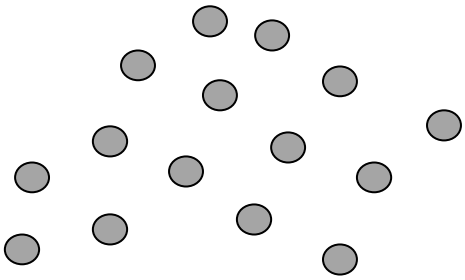

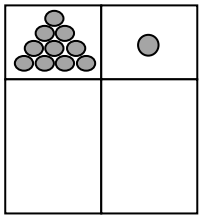

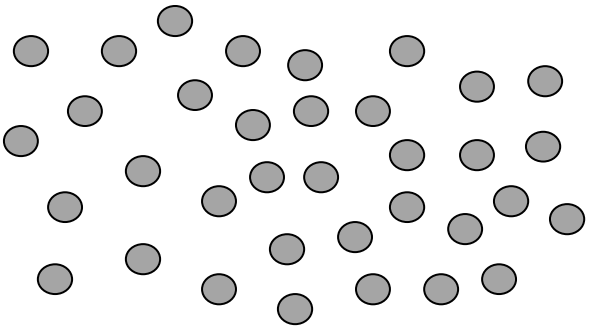

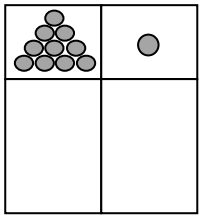

Fais des paquets de 10 perles, complète le tableau, écris l'opération et le résultat en lettres.

_____

_____

_____

_____

_____

_____

_____

_____

Prénom: _____ Date: _____

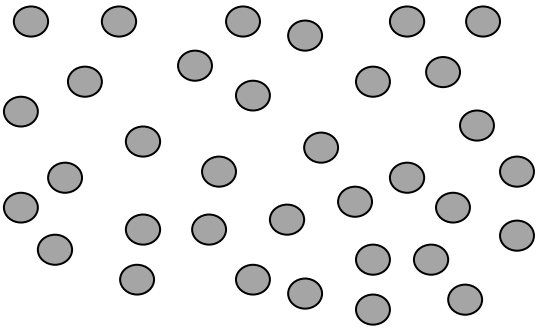

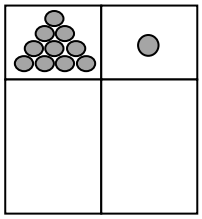

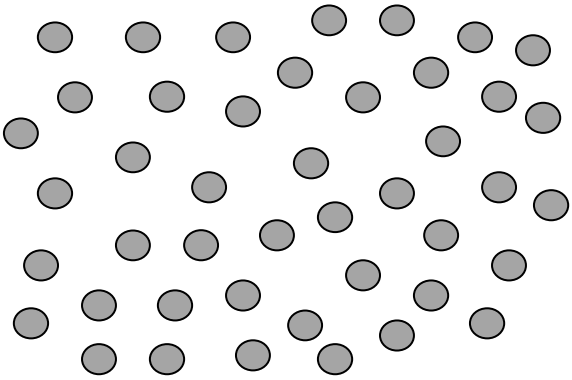

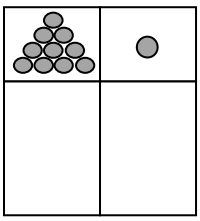

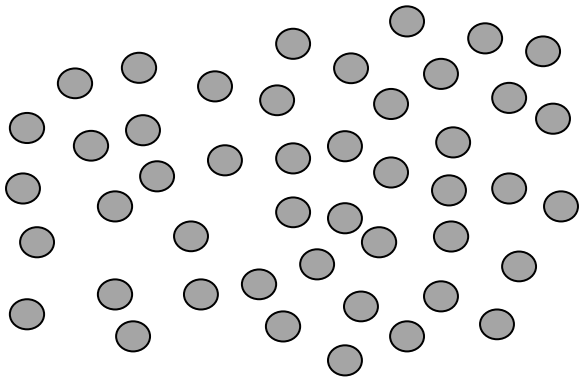

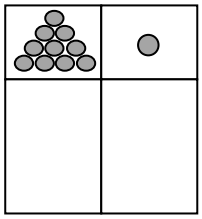

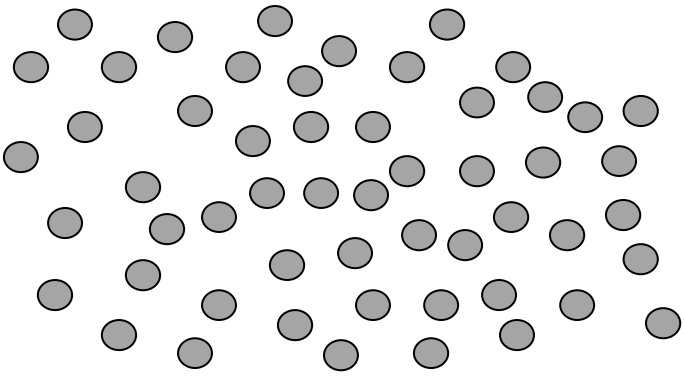

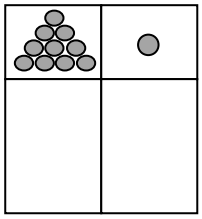

Fais des paquets de 10 perles, complète le tableau, écris l'opération et le résultat en lettres.

_____

_____

_____

_____

_____

_____

_____

_____

Prénom:_____ Numération

Date: _____

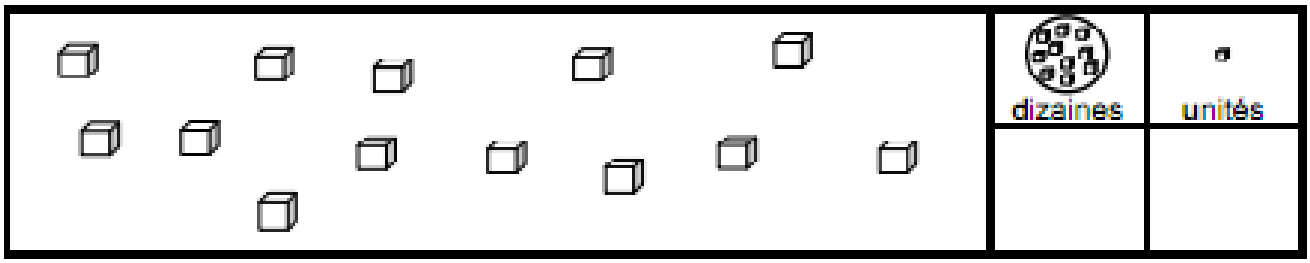

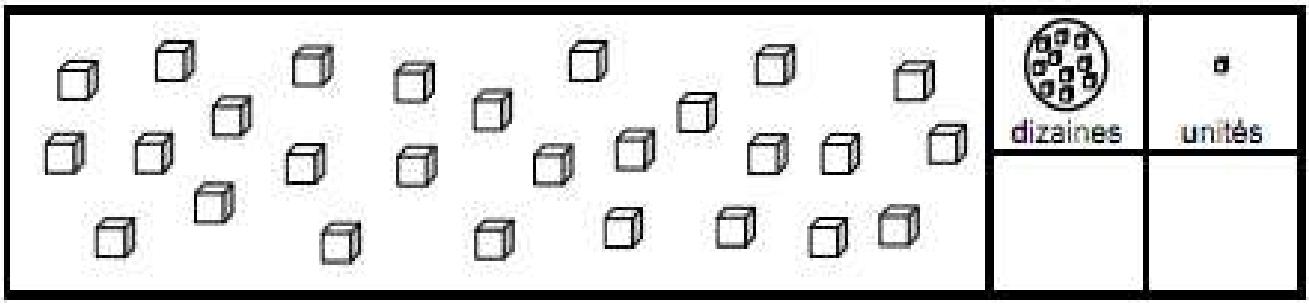

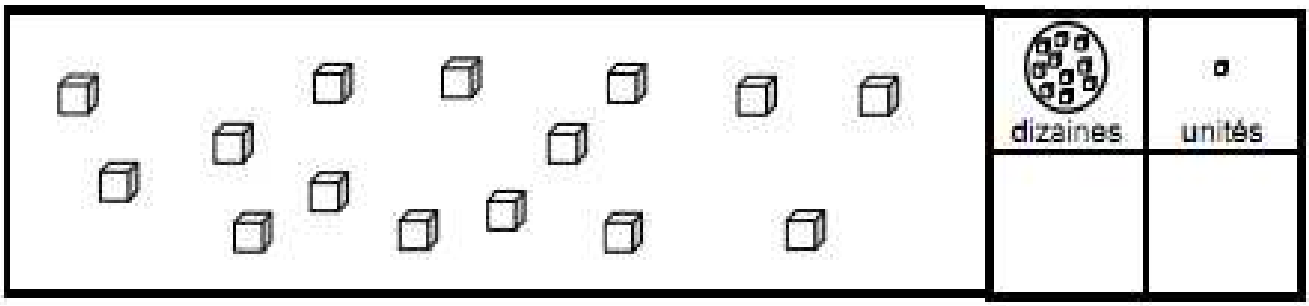

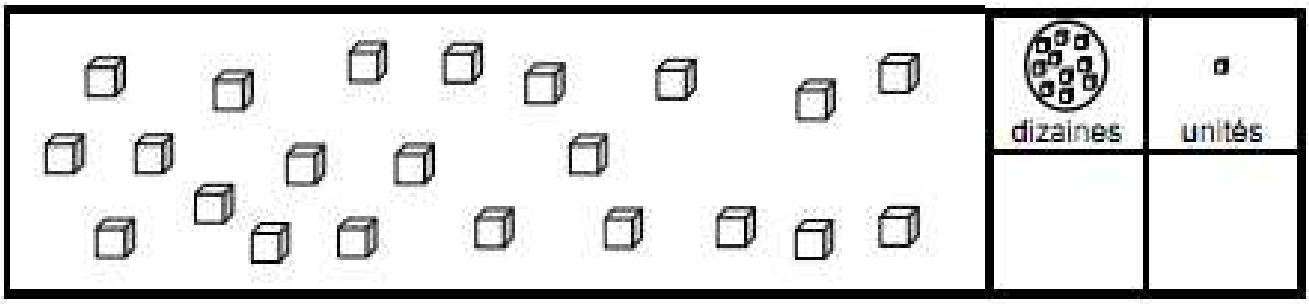

Regroupe ses cubes par paquets de 10 et complète comme l'exemple.

Prénom: _____ Date: _____

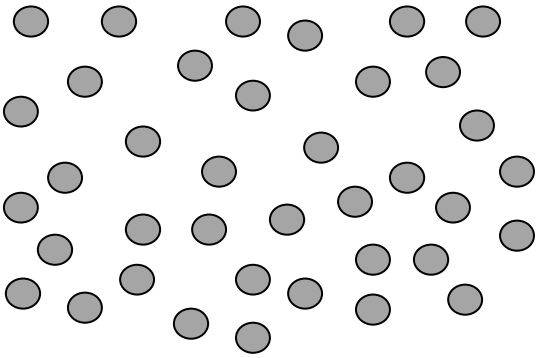

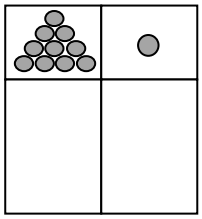

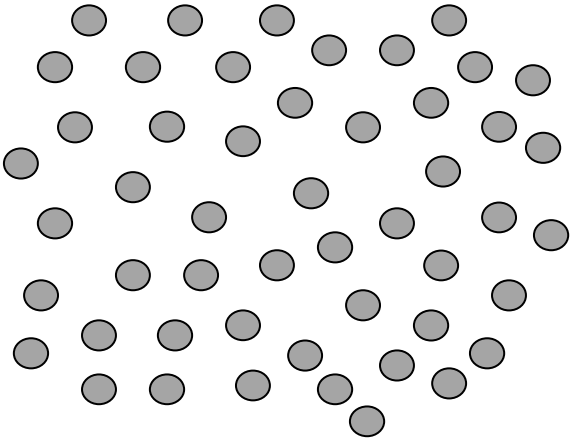

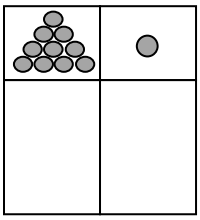

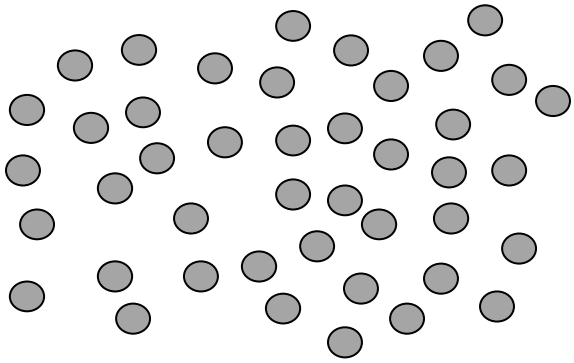

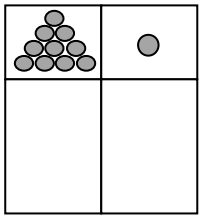

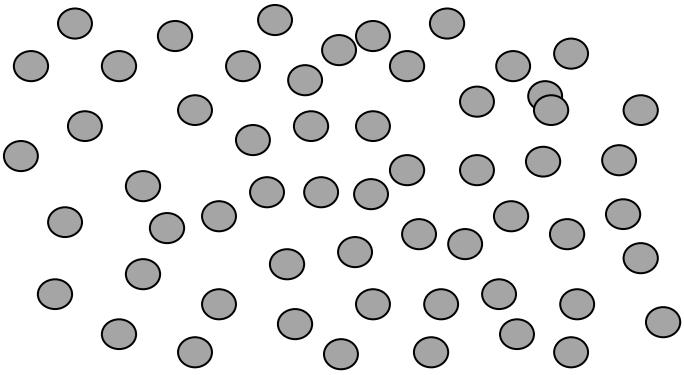

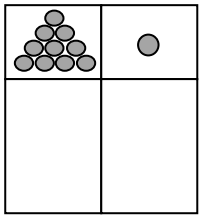

Fais des paquets de 10 perles, complète le tableau, écris l'opération et le résultat en lettres.

_____

_____

_____

_____

_____

_____

_____

_____